VYPOČÍTEJ

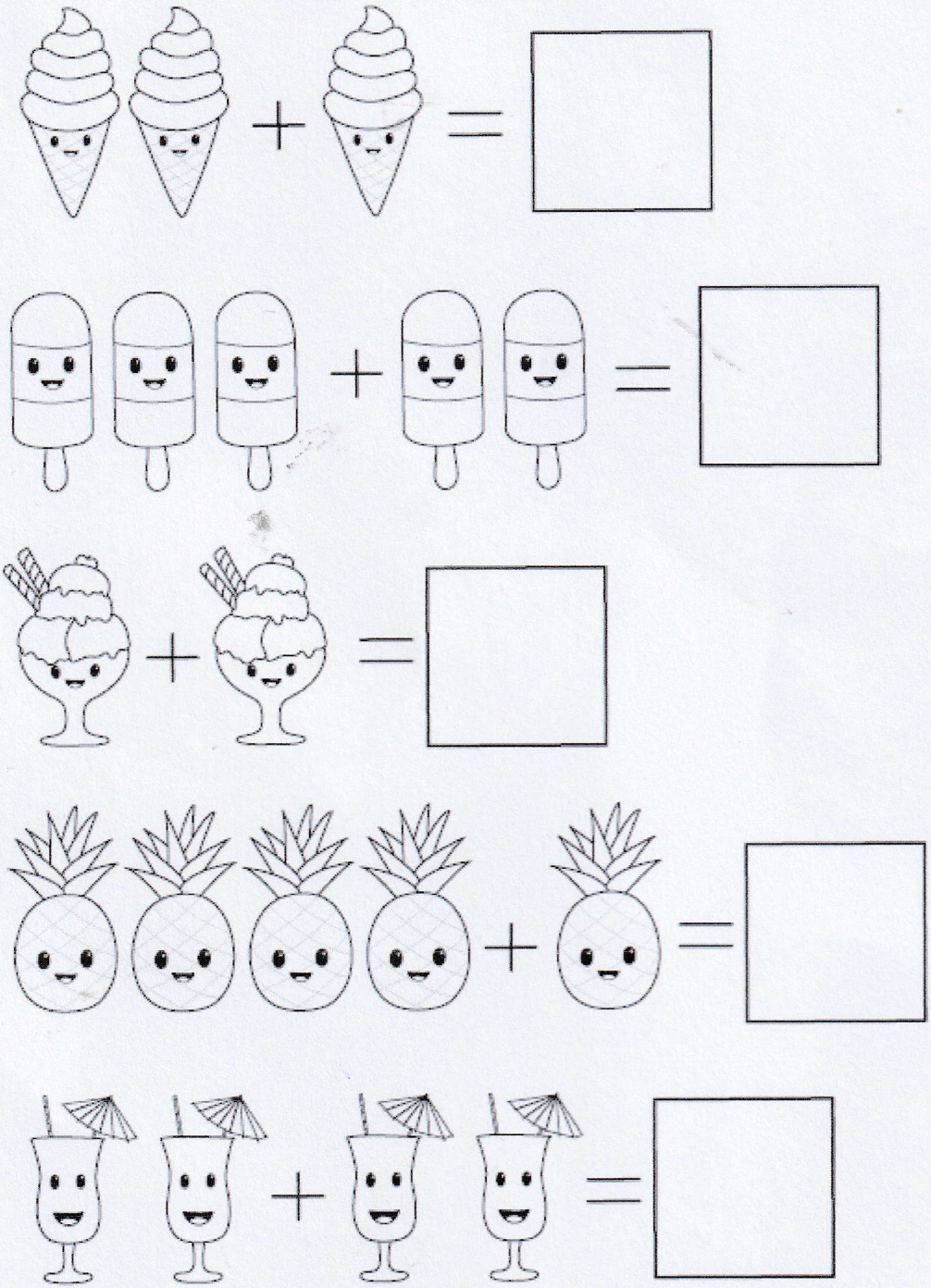

3	5	2
5	4	