VYPOČÍTEJ

3x6 =	2x6 =
5x2 =	3x4 =
2x3 =	4x8 =
3x5 =	4x7 =
2x7 =	3x9 =
5x6 =	5x7 =
2x8	2x4 =